Safari Addition

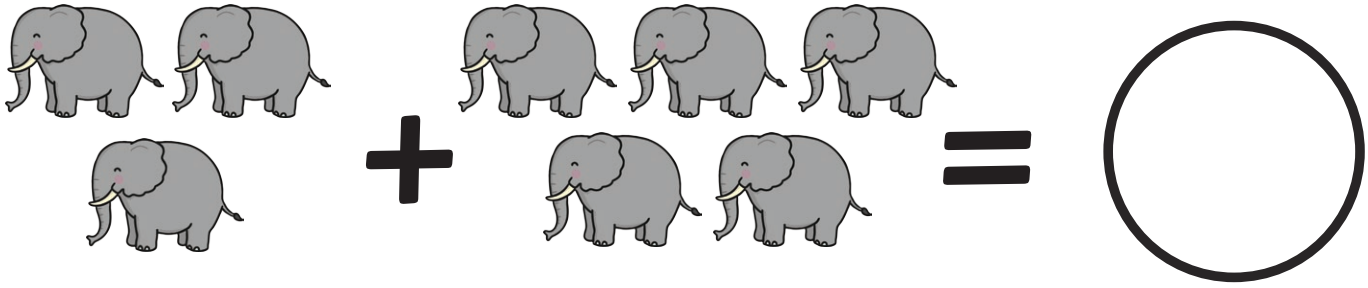

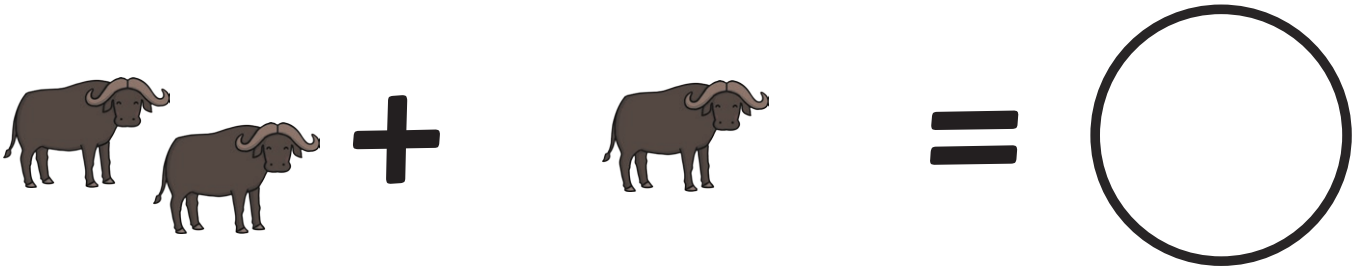

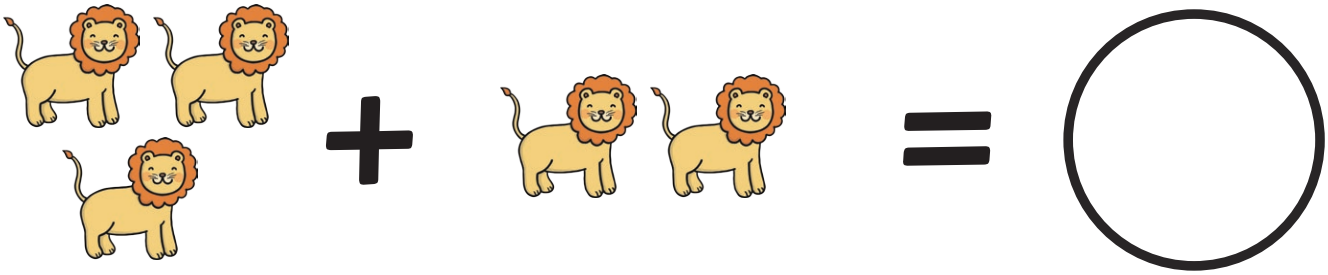

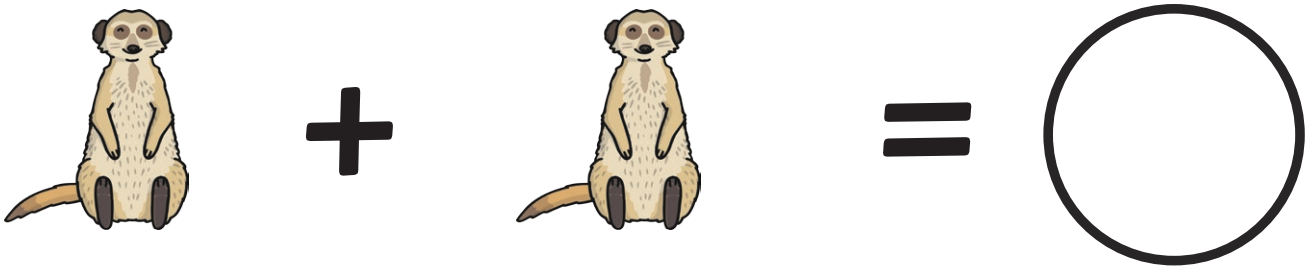

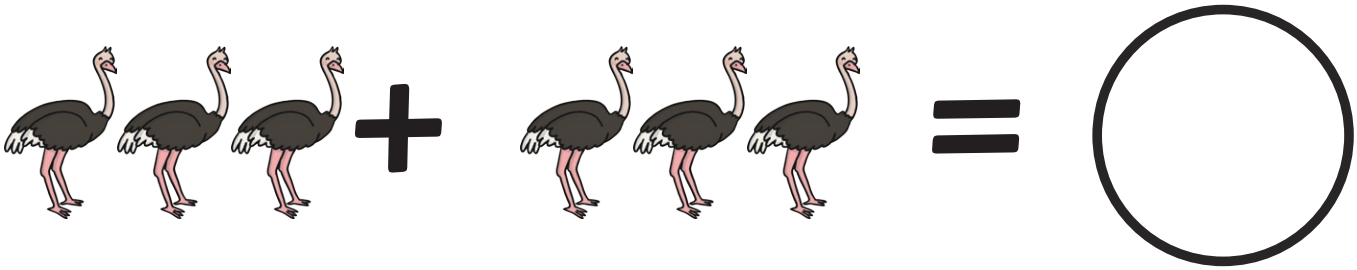

Write the answers in the circles.